NUMBER SENTENCE SPIDERS

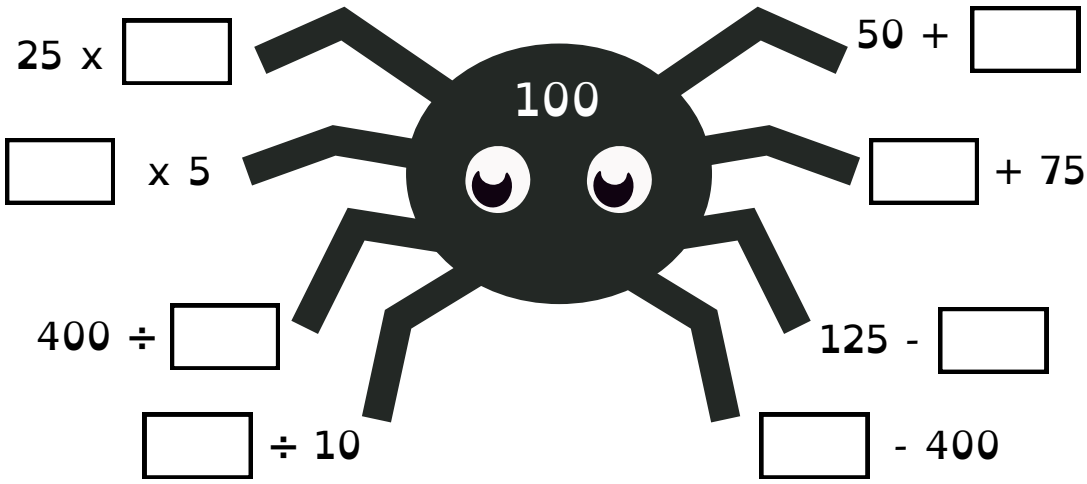

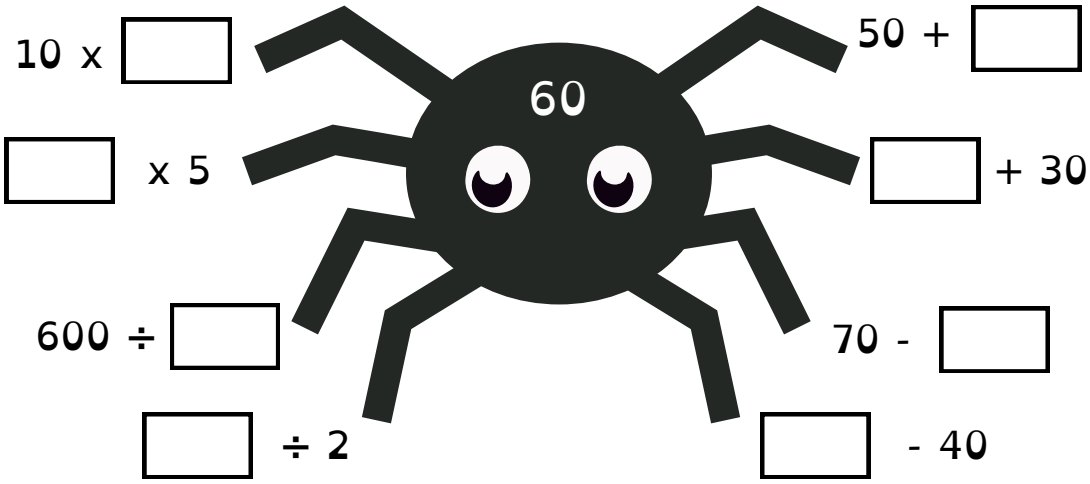

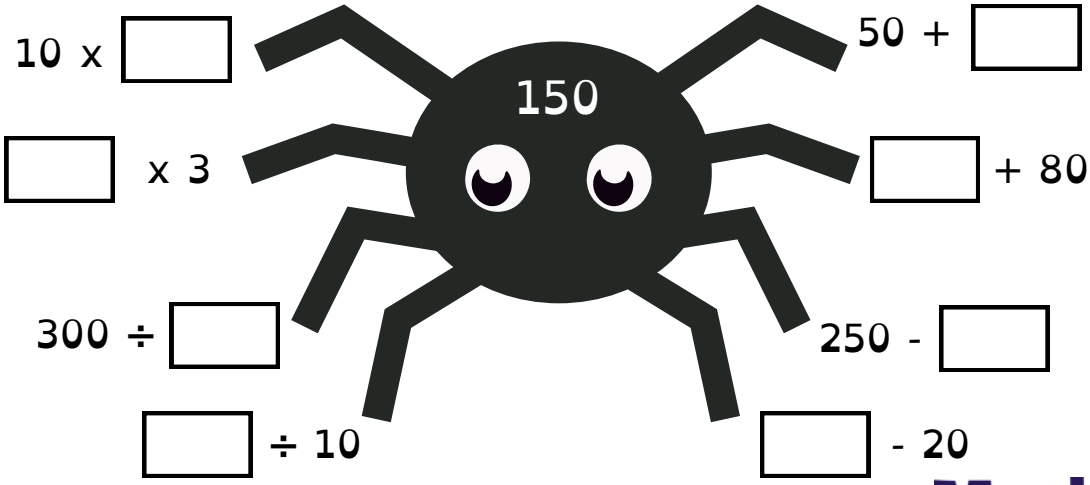

Each spider's leg should have a calculation equal to the number on its body. Can you find the missing numbers?

MathShed

ANSWERS

NUMBER SENTENCE SPIDERS

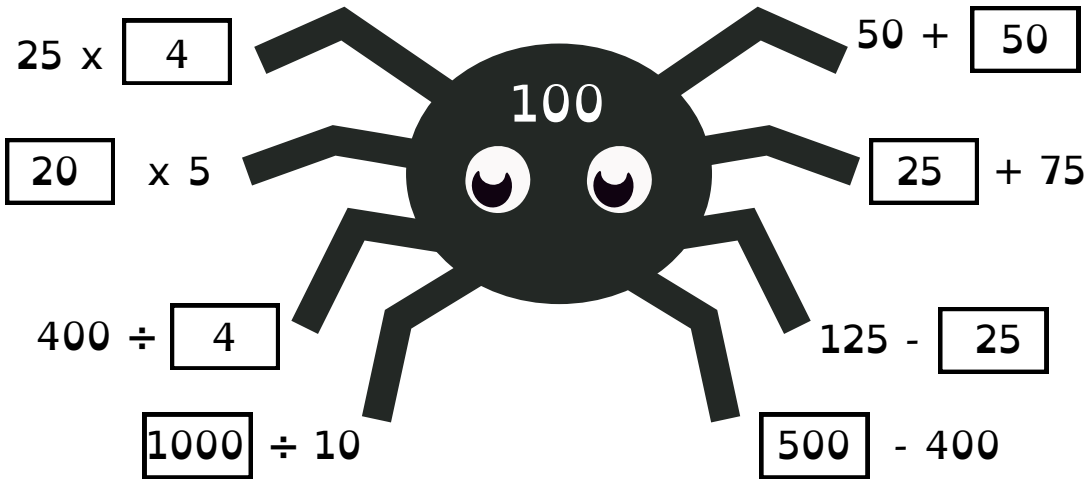

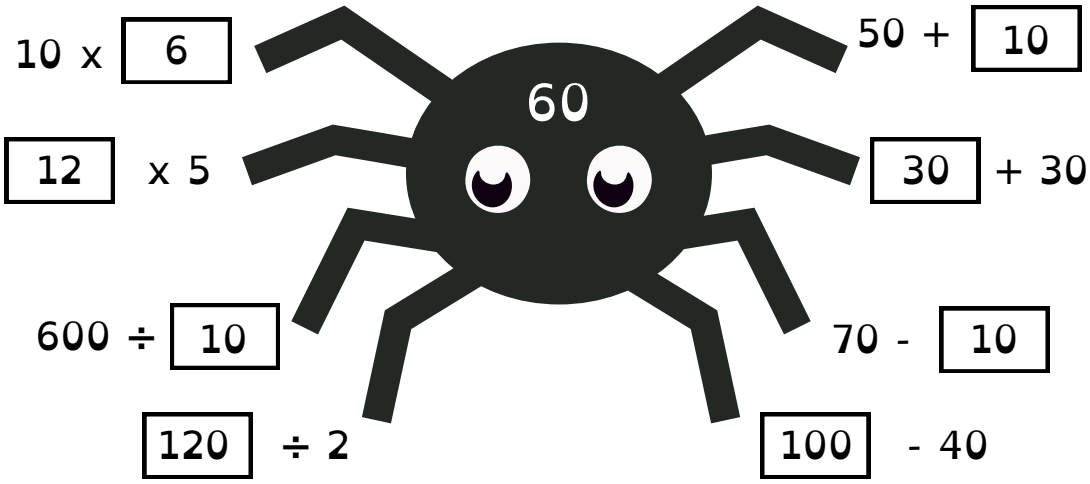

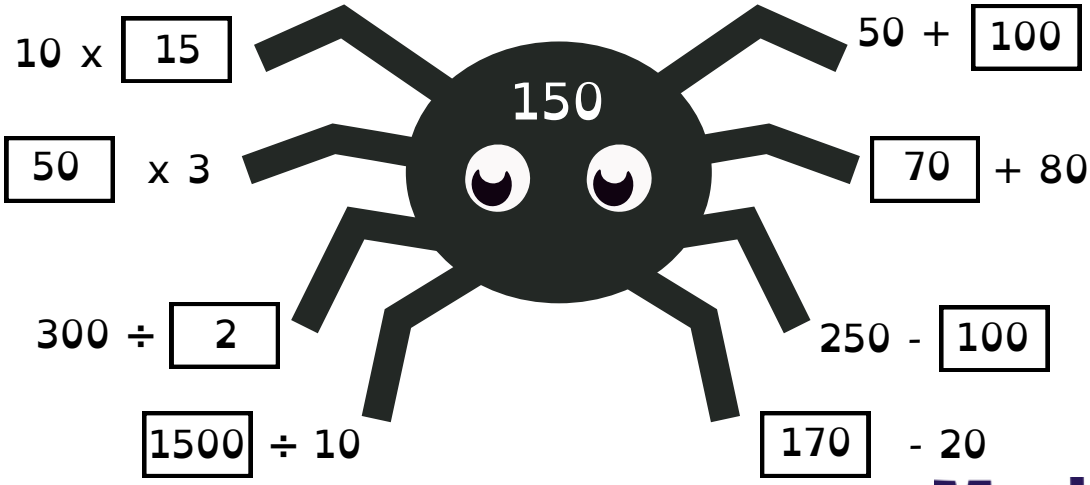

Each spider's leg should have a calculation equal to the number on its body. Can you find the missing numbers?

MathShed